UNIDAD 1
Matemáticas

EV

Nombre y apellidos: .....

Curso: ..... **Fecha:** .....

● Cuenta y escribe el número.

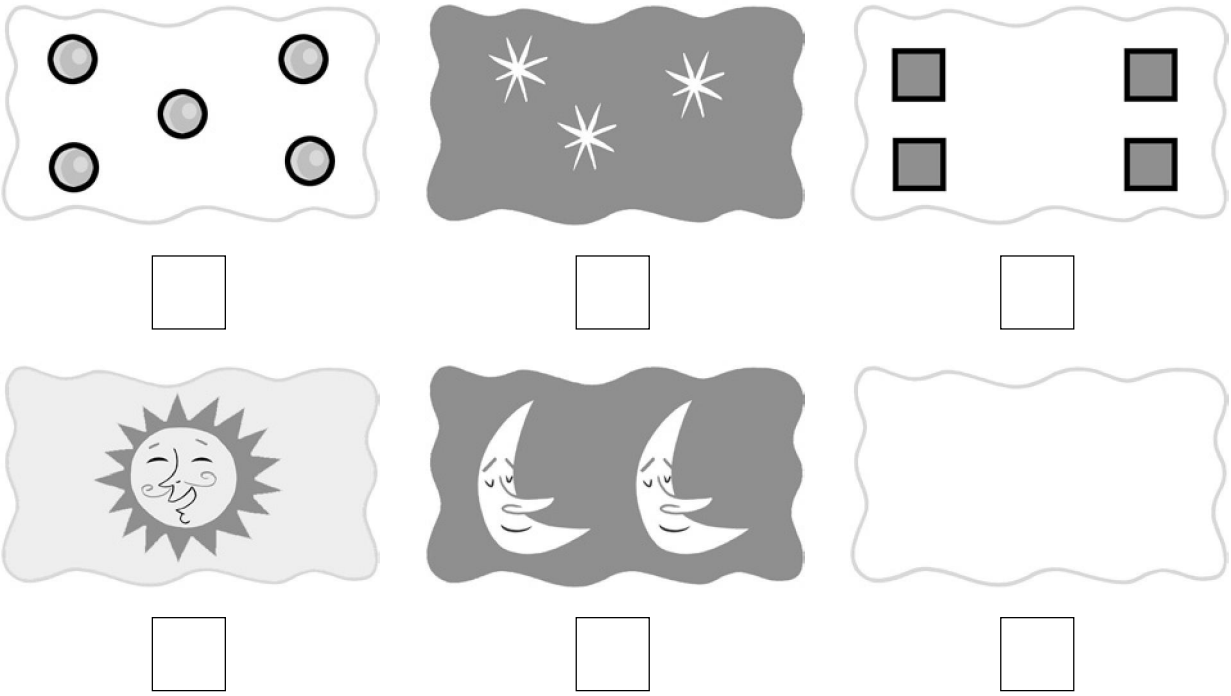

● Dibuja tantos elementos como indican los números.

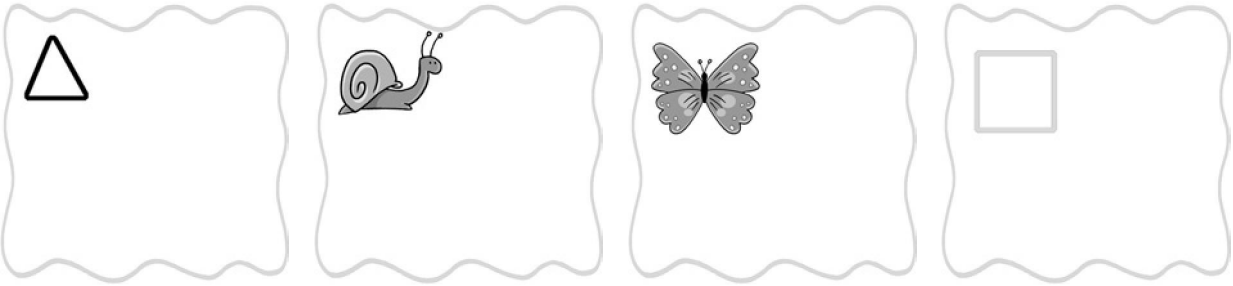

5 3 4 2

● Completa.

0	1				
5	4				

© GRUPO ANAYA, S.A., Tengo todo 1. Educación Primaria. Material fotocopiable autorizado.

EV

Nombre y apellidos: .....

Curso: ..... **Fecha:** .....

- Suma.

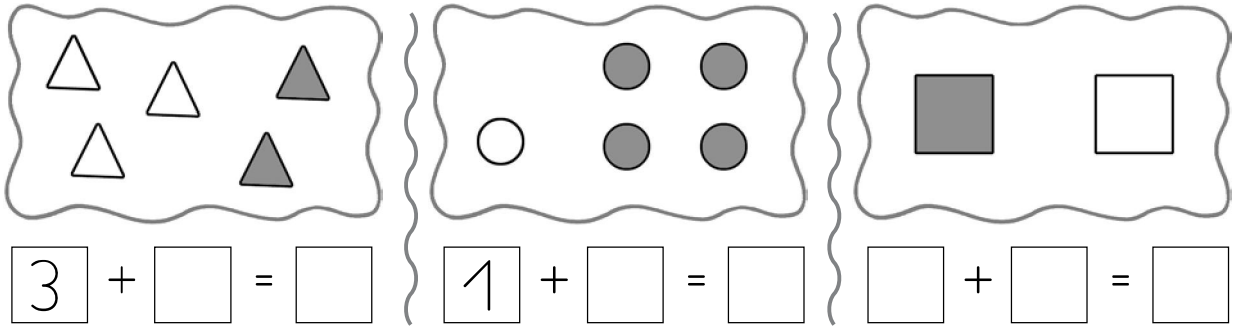

- Dibuja muchos 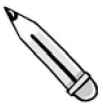 pocas 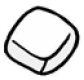 .

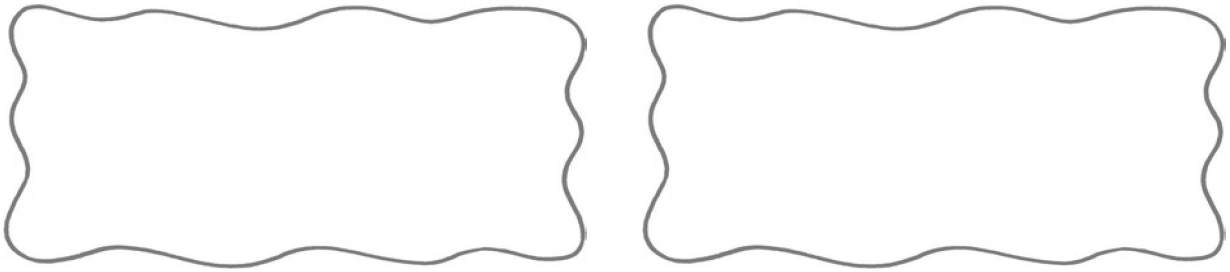

- Rodea las peceras que tienen algún 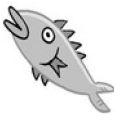 y tacha la que no tiene ninguno.

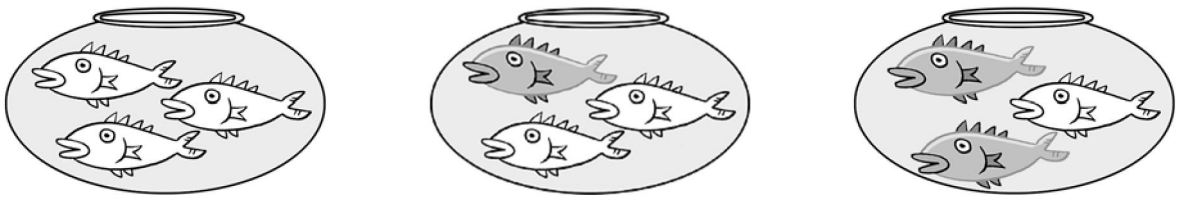

- Dibuja el tamaño que falta.

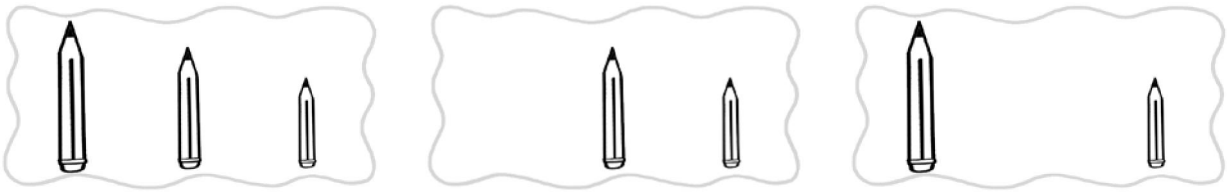

© GRUPO ANAYA, S.A., Tengo todo 1. Educación Primaria. Material fotocopiable autorizado.